3 Écris la somme contenue dans chaque portemonnaie.

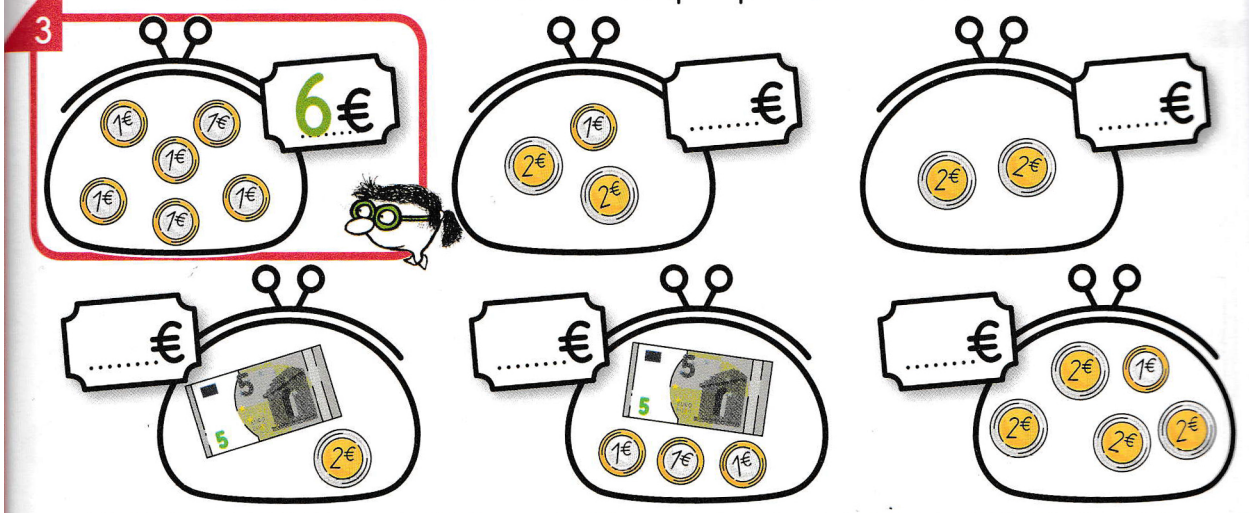

4 Barre ce qui est en trop pour payer exactement les objets à acheter.

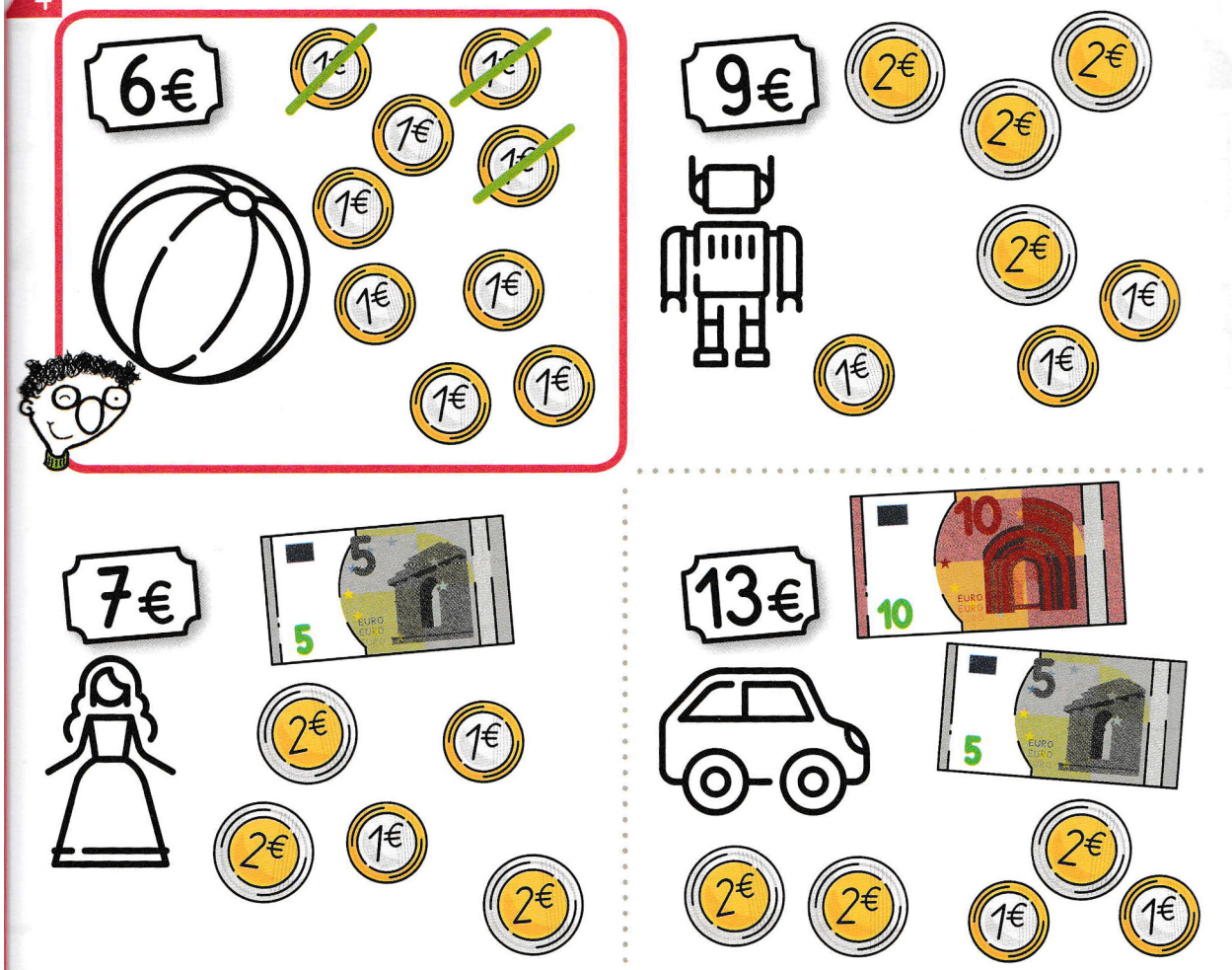

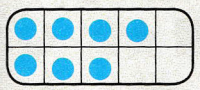

7 + ... = 8

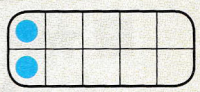

2 + ... = 8

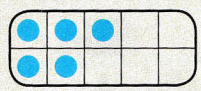

5 + ... = 8

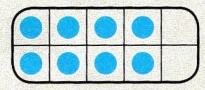

8 + ... = 8